Name_____ Date_____

Intervals II

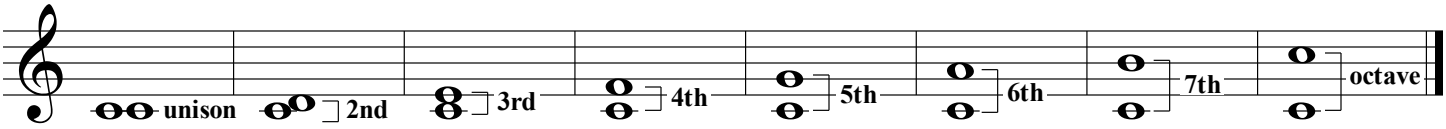

Use this chart to help complete the exercises below.

1.

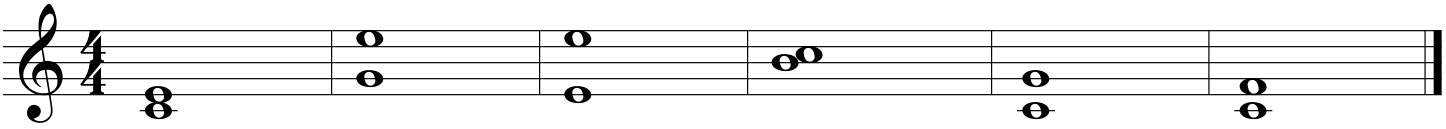

Name these harmonic intervals.

2.

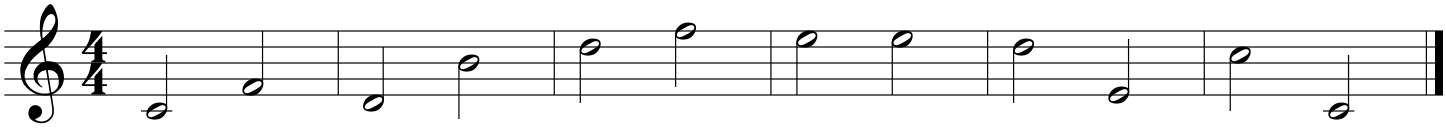

Name these melodic intervals.

3.

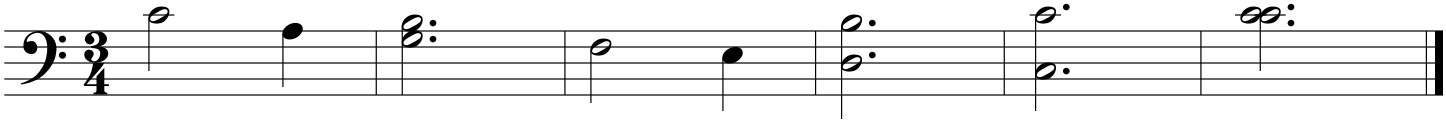

Name these intervals.

4.

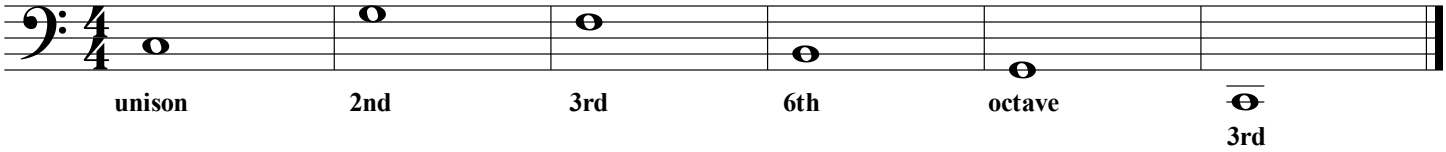

Write the indicated harmonic interval above the given note.

5.

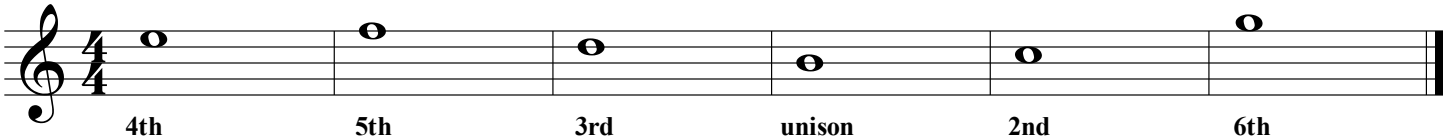

Write the indicated harmonic interval *below* the given note.

6.

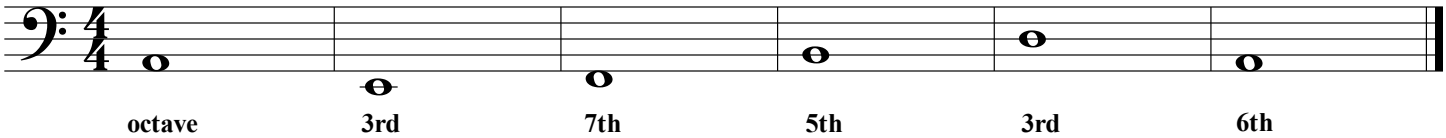

Write the indicated harmonic interval above the given note.

Finale® Worksheets, Copyright © 2009 by MakeMusic, Inc.
MakeMusic grants permission to duplicate this worksheet for non-profit, educational use only, provided each copy includes this copyright notice.
Copies may not be sold or included in any materials offered for sale to the general public.